
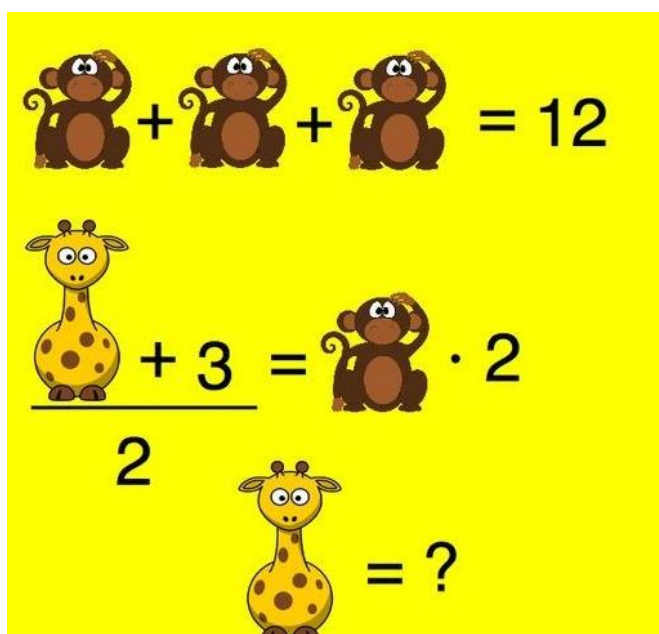


1. rébus



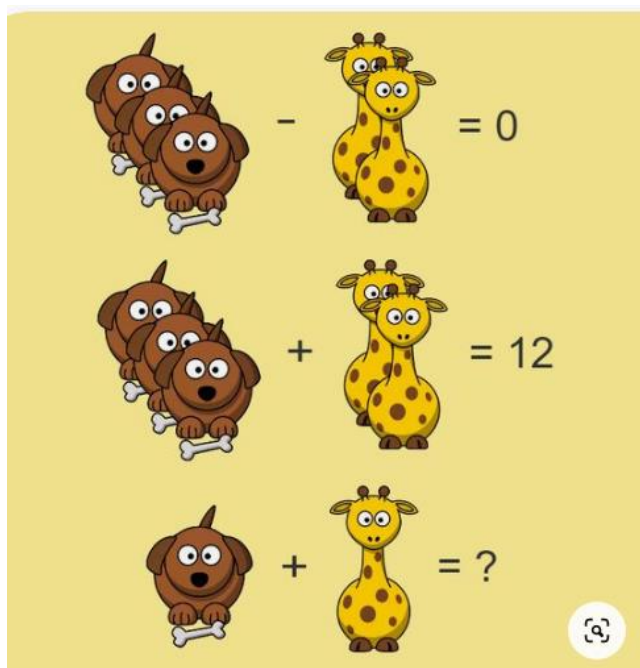
VÝSLEDEK:

2. rébus




VÝSLEDEK:

3. rébus



VÝSLEDEK:

4. rébus



VÝSLEDEK:

5. rébus

$$\begin{array}{l} \text{Yellow Egg} + \text{Yellow Egg} + \text{Yellow Egg} = 30 \\ \text{Yellow Egg} + \text{Red Egg} + \text{Red Egg} = 18 \\ \text{Red Egg} - \text{Blue Egg} = 2 \\ \text{Blue Egg} + \text{Yellow Egg} + \text{Red Egg} = ? \end{array}$$

VÝSLEDEK: